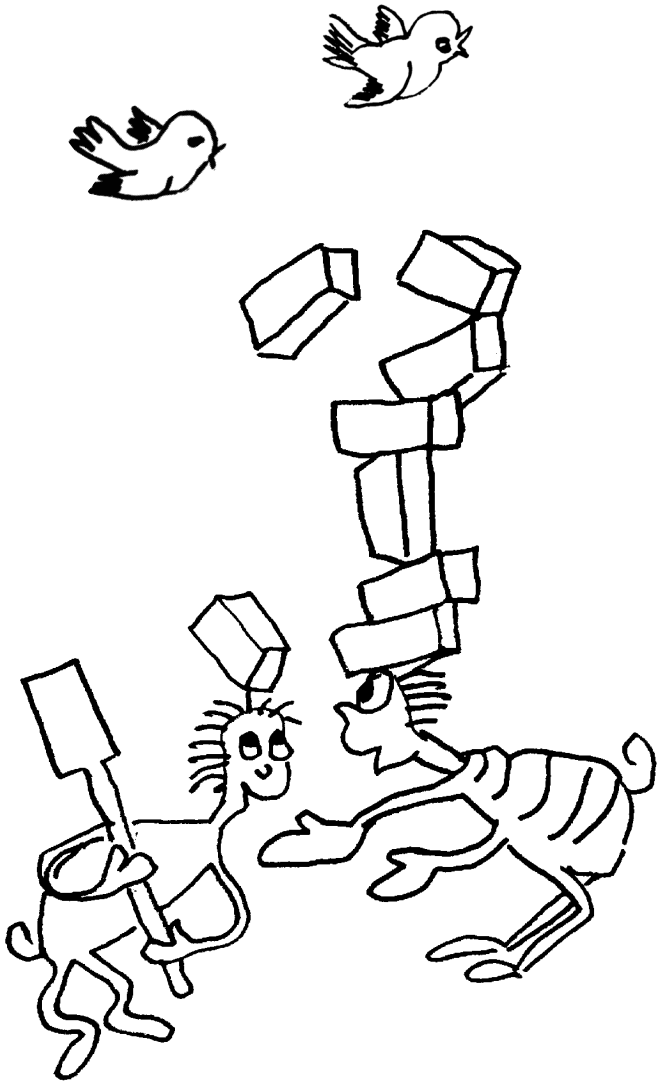

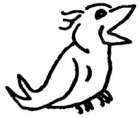

Colour the squares.

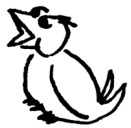

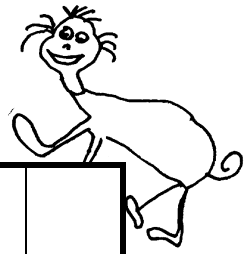

0+1										
1+1										
2+1										
3+1										
4+1										
5+1										
6+1										
7+1										
8+1										
9+1										

Teachers' Notes: Use 2 colours to represent each sum. Note the ascending pattern in the grid.

© Jays' Education

Work out the sums, join the kites with their strings.

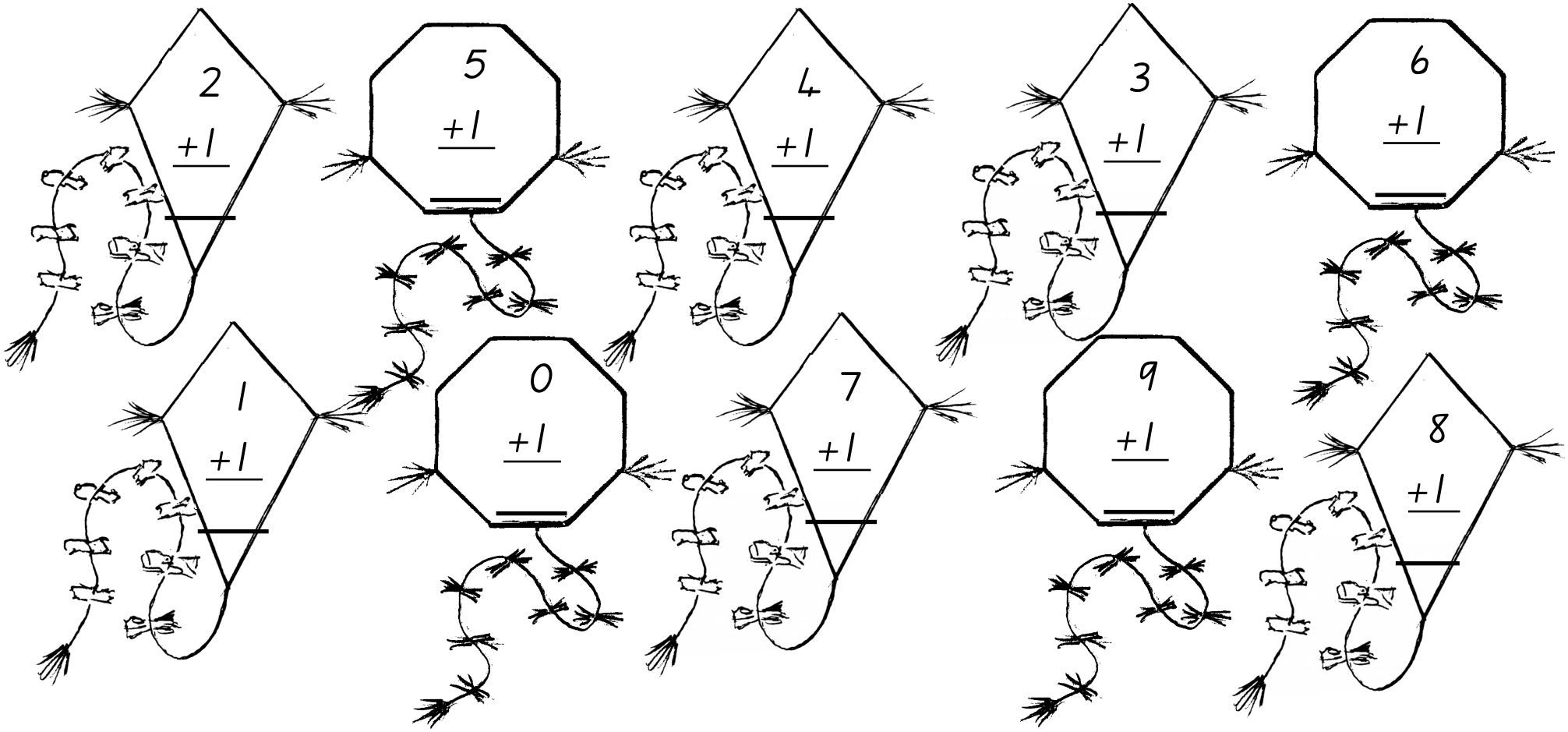

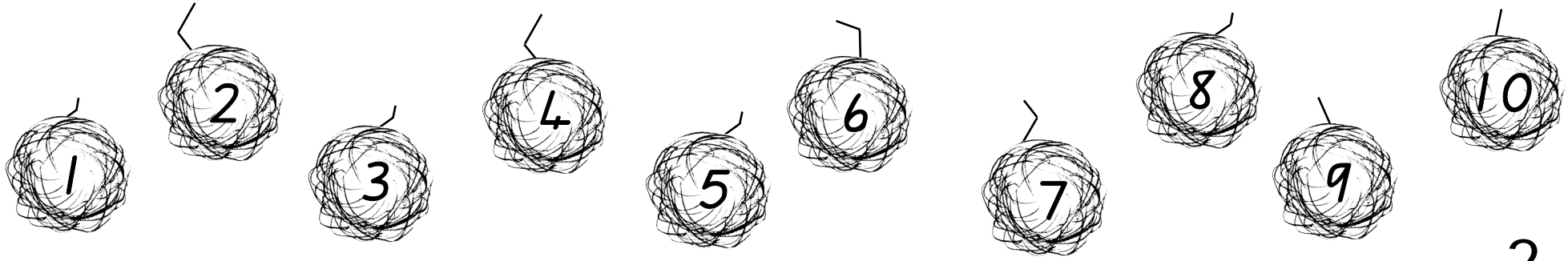

© Jays' Education

3+1 = ___

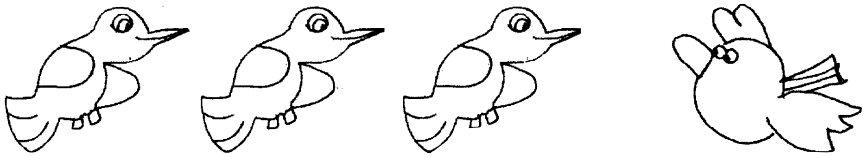

1+1 = ___

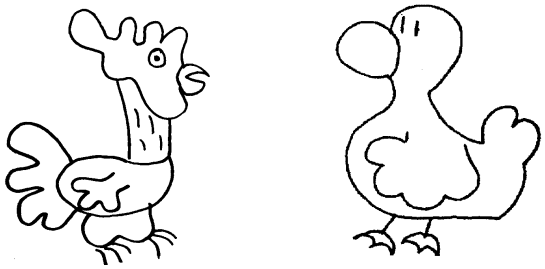

2+2= ___

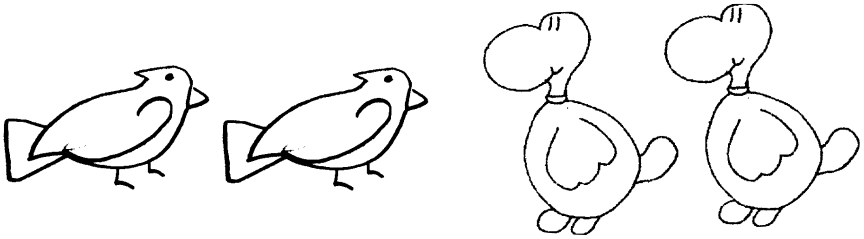

2+1 = ___

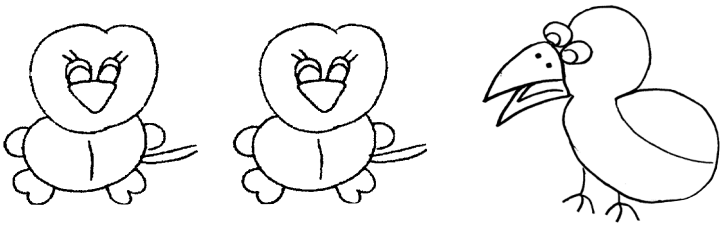

3+2= ___

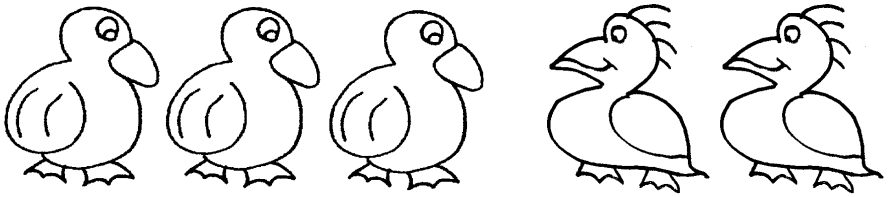

4+1 = ___

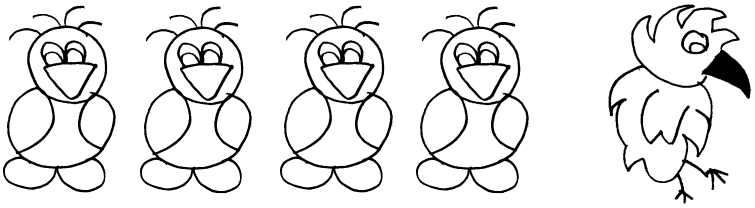

Teachers' Notes: Count the birds in each row, write the total to each sum to finish the addition sentences. Colour the 2 groups of birds in each line to match the additions.

Colour the balloons to match the sums.

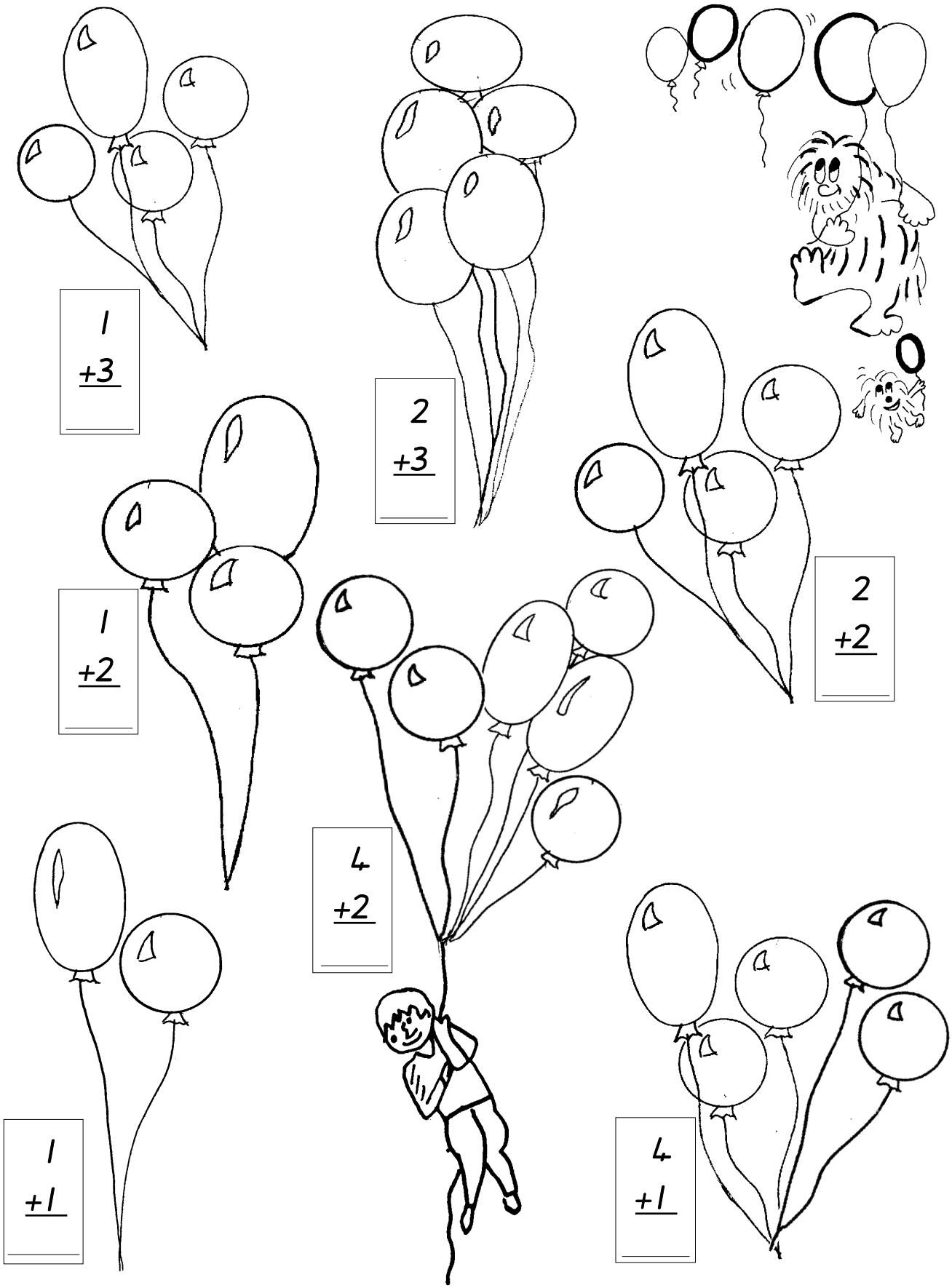

Teachers' Notes: Use 2 different colours for each set to express the addition patterns. Write the total to each sum.

Addition up to 10
© Jays' Education

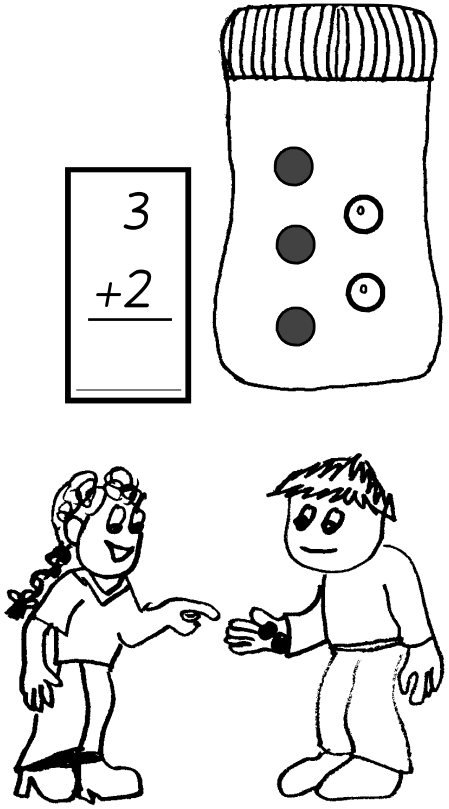

Put the right set of marbles in each jar.
How many marbles are in the jar?

3
+2
_____

4
+1
_____

3
+1
_____

1
+1
_____

4
+2
_____

2
+1
_____

5
+1
_____

2
+2
_____

Teachers' Notes: Draw two sets of marbles in each jar to match the sums.

© Jays' Education